# JAI HIND COLLEGE

# (AUTONOMOUS)MUMBAI

## Syllabus for B.Voc Travel & Tourism Mgt. Entrance Exam 2021

**Instructions:**

1. The duration of the Entrance exam will be 1.5 hours to be held online in objectives (MCQ)format
2. The entrance exam will have questions on five different sections (Class X-XII level)
3. The syllabus and format will be as follows-

| **Section** | **Syllabus** | **Number of questions to beattempted** | **Marks** |
|---|---|---|---|
| English | General English, understanding and | 30 questions | 35 marks |
| Section 1A | Grammar Usage | 20 questions (0.5 marks each) | 10 marks |
| Section 1B | Comprehension | 1 question withthree parts | 7 marks |
| Section 1C | Communication intelligence/Etiquettes | 9 questions (2 marks each) | 18 marks |
| Section 2 | General Awareness(basic geography, environment, heritage and economics, science up to Class X Level) | 20 questions (1 mark each) | 20 marks |
| Section 3 | Data Interpretation, Quantitative and Logical Reasoning (Pie charts, Bar diagrams, table based analysis, Average, Logical Sequence of Words,reasoning, logical deduction) | 10 questions (2 marks each) | 20 marks |
| Section 4 | Digital Skills(Computer applications) | 10 questions (1.5 marks) | 15 marks |
| Section 5 | Values and Ethics | 5 questions (2 marks each) | 10 marks |
| Total | 5 Sections | 75 questions | 100 marks |

# Entrance Exam Sample Paper for B.Voc Travel & Tourism Mgt.

## ➢ Section 1A : English grammar and Language skills:

**1.I have never gone to Japan. I know__people there.**

A few
B a few
C many
D most of
**Ans: A**

**2.Divya___since she arrived.**

A talks
B talking
C is talking
D has been talking.
**Ans: D**

**3.Indirect of - Gandhiji said, "Truth is god".**

A Gandhiji said that truth was god
B Gandhiji said that truth wins at the end
C Gandhiji said that truth is god
D According to Gandhiji, truth is god
**Ans: C**

**4. "No, not now." – The question must be**
A What are you doing now?
B Where are you going now?
C May I call you?
D How are you?
**Ans: C**

**5.I had to walk 5 km yesterday as I had__rupees for fare.**
A few
B a few
C little
D a little
**Ans: A**

**6. Early to bed and early to rise___a man healthy, wealthy and wise.**

A make
B makes
C shall make
D made
**Ans: B**

**7. No, I don't have the details___(ready at hand immediately available), but you can look itup the internet.**

A in my shoes
B behind the scenes
C at my door steps
D at my fingertips
**Ans: D**

**8._____to the White Rann of Kutch?**

A Have you ever been
B Are you ever
C Have you ever
D Did you ever have
**Ans: A**

9. **Pick up a suitable word from the options which can replace: CAUTIOUSLY**

A Genuinely
B Carefully
C Secretly
D Somewhat
**Ans: B**

10. **Which one of the following sentences is the correct one?**

A She is both a dancer or a poetess.
B She is both a dancer nor a poetess.
C She is both a dancer and a poetess.
D She is both a dancer as well as a poetess
**Ans: C**

## SECTION 1B

## COMPREHENSION PASSAGE

All along a 450–mile stretch of west coast America is the home of the tallest trees in the world. Once, in this narrow hinterland of the Pacific Coast, from central California to southern Oregon, were two million acres of these trees, the Coast Redwood. Today there are just a few hundred acres of them in Redwood Belt's scattering of State Parks, protected forest reserves amidst which are stands of the giants.

About 25 miles due south of San Jose and the heart of Silicon Valley is one of the smaller of these stands, just 40 acres in the midst of the 4650–acre Henry Cowell Redwoods State Park. And there I found myself one morning not so long ago peering up to spot the tops of trees that seemed to be touching the skies. All I got was a crick in the neck. A tip for other Escapists': Stick to looking at the thick and rough-barked trunks.

But even looking at a trunk when you try to grab a view of The Giant's trunk from close can be quite a challenge. The Giant, the star of the Park, has a trunk with a circumference of over 50 feet and a diameter of 17 feet. Maybe you can, but I couldn't take it all in. Nor could I come anywhere near taking in the whole 275 feet of the Giant's height. Once the tallest Redwood, it lost its title when a storm several years ago knocked down 75 feet of its top to bring it to its present height. But it'll need the mother of all storms for its record of being the oldest tree in the park – an estimated 2000–plus years old – to be knocked down.

You wonder at such a giant growing from a tiny seed; 100,000 seeds to a pound will giveyou an idea of how tiny! You wonder too about the marvel of a root system that sinks only six to twelve feet holding up such giants till the range you are talking to explain that the roots spread laterally and intertwine with the roots of other Redwoods to create a carpet.

Attempt the following questions on the basis of the passage you have read:

(a) The Redwood forests are protected because of…….. .

(i) they are very old
(ii) they deserve the status of National Parks
(iii) they are worth a visit
**(iv)** all of the above
**Answer: (iv)**

(b) The Giant's height once was …….. .

(i) 265 feet
(ii) 250 feet
(iii) 275 feet
(iv) 270 feet
**Answer: (ii)**

(c) Find the word from the passage which means the same as "to be filled with wonder". (para 4)
Answer: marvel

## SECTION 1C

### Communication intelligence /Etiquettes

1. **Once you are in someone's personal office, you can create a level of rapport by:**

A Asking them questions about their specific job function for their company.

B Tell them about your specific job function within your company.

C Make comments about the building, facility or some aspect of their office .D Talk about personal life

**Ans: C**

**2. If you walk into the office of a person you do not know, do you offer to shake theirhand?**

A Yes. It's important to be a gracious guest when entering someone's office.B No. You enter their office slowly (with a pleasant expression on your face)and wait for them to offer to shake your hand; only then do you extend your hand for a handshake.

C You introduce yourself first, and then you initiate a handshake with them.D You do not need to shake hands

**Ans: B**

**3. You're attending a conference and you'd like to have the card of a senior executiveyou meet. How do you get it?**

A You offer them your card and ask them for theirs.

B You tell them you need their card so you can remember their name.

C You create an opportunity and establish rapport with them and develop a specific reason for them to ask you for your card in hope that they will offeryou theirs.

D You take help of a colleague to get their card

**Ans: C**

## SECTION 2 - 20 MARKS

## General Awareness

**(History, Heritage, Geography, Environment, Economics, Current Affairs)**

**1. Which of the following statement is true about Ajanta caves?**

A Ajanta caves were excavated between the 2nd century and 6th century.
B They depict the story of Jainism
C Ajanta caves are excavated in an elephant shoe-shaped rock surface.
D The caves are believed to be made in 2 distinct periods: Gupta period and Vakataka period

Ans: A

**2. Which of the following statement is not true about Ajanta caves?**

A Ajanta caves were tagged as the UNESCO World Heritage Sites in 1983.
B Currently, these caves are taken care of by the Archeological Survey of India
C The general style of paintings at The Ajanta caves seems to have influenced paintings in Tibet and Sri Lanka
D Ajanta caves were excavated between the 12th century and 16th centuries.

Ans: D

**3.Where are Ellora caves situated?**

A Madhya Pradesh
B Maharashtra
C Andhra Pradesh
D Rajasthan

**Ans: B**

**4.Which of the following statement is not true about Sanchi Stupa?**

A It is situated at Sanchi in Raisen district of Madhya Pradesh.
B It is situated in Aurangabad district of Maharashtra
C Sanchi tagged as the World Heritage site by UNESCO in 1989.
D Stupa at Sanchi is the oldest stone composition in India and was originally commissioned by the emperor Bindusara

**Ans: D**

**5.Who among the following foreign travellers came to India during the reign ofChandragupta II?**

A Hiuen-Tsang
B Fa Hein
C Megasthenes
D Ibn Batuta

**Ans: B**

**6.The best specimens of Mauryan art are represented by their___**

A Temples
B Seals
C Pillars
D Tools
**Ans: Pillars**

**1. To which king from early India does the legacy of the Lion capital at Sarnath belong to?**

A Chandragupta

B Ashoka

C Kanishka

D Harsha

**Ans B**

**8. The Venetian traveler who travelled with his wife and reached Vijayanagar around 1420was?**

A AthanasiusNikitin

B Nicolo de Conti

C Ibn Batuta

D Ferishta

**Ans: B**

**9.The pass located at the southern end of the Nilgiri Hills in south India is called**

A the Palghat gap

B the Bhorghat pass

C the Thalgat pass

D the Bolan pass

**Ans: A**

**10. The Yarlung Zangbo river, in India, is known as**

A Ganga

B Indus

C Brahmaputra

D Mahanadi

**Ans: C**

**11. The only state in India that produces saffron is**

A Assam

B Himachal Pradesh

C Jammu and Kashmir

D Meghalaya

**Ans: C**

**12. The oldest rocks in India are reported from**

A Dharwar region, Karnataka

B Aravalli range, Rajasthan

C Vindhyan range, Madhya Pradesh

D Siwalik range, Punjab

**Ans: A**

**13. Which of the following is not a biotic element?**

A Birds

B Sunlight

C Forests

D Animals

**Ans: B**

**14. Which of the following is a renewable resource?**

A Fish

B Coal

C Petroleum

D Iron-ore

**Ans: A**

**15. Which of the following is an impact of global warming?**

A Deforestation

B Rise in sea level

C Waste generation

D Rapid increase in population

**Ans: B**

**16. In which of the following layers of the atmosphere is ozone shield found?**

A Troposphere

B Exosphere

C Stratosphere

D Mesosphere

**Ans:C**

**17. Which of the following is a consequence of ozone layer depletion?**

A Skin cancer in humans
B Lower production of phytoplankton
C Hampers growth of terrestrial plants
D All of the above

**Ans: D**

**18. When was the Central Pollution Control Board (CPCB) set up?**
A 1964
B 1974
C 1984
D 1994

**Ans: B**

**19. Which of the following is the modern concept of development?**
A Economic development
B Economic growth
C Sustainable development
D Human development

**Ans: C**

**20. Which of the following is a conventional source of energy?**
A Sun
B Wind
C Dried dung
D Tides

**Ans: C**

## SECTION 3- 20 MARKS

## Data Interpretation and Logical Reasoning

**1. Here are some words translated from an artificial language.**
I. *moolokarn* means blue sky
II. *wilkospadi* means bicycle race
III. *moolowilko* means blue bicycle

**Which word could mean "racecar"?**

A wilkozwet

B spadiwilko

C moolobreil

D spadivolo

Ans: D

**2. Here are some words translated from an artificial language.**
I. *agnoscrenia* means poisonous spider
II. *delanocrenia* means poisonous snake
III. *agnosdeery* means brown spider

Which word could mean "black widow spider"?

A deeryclostagnos

B agnosdelano

C agnosvitriblunin

D trymuttiagnos

Ans: Ans C

**3.**

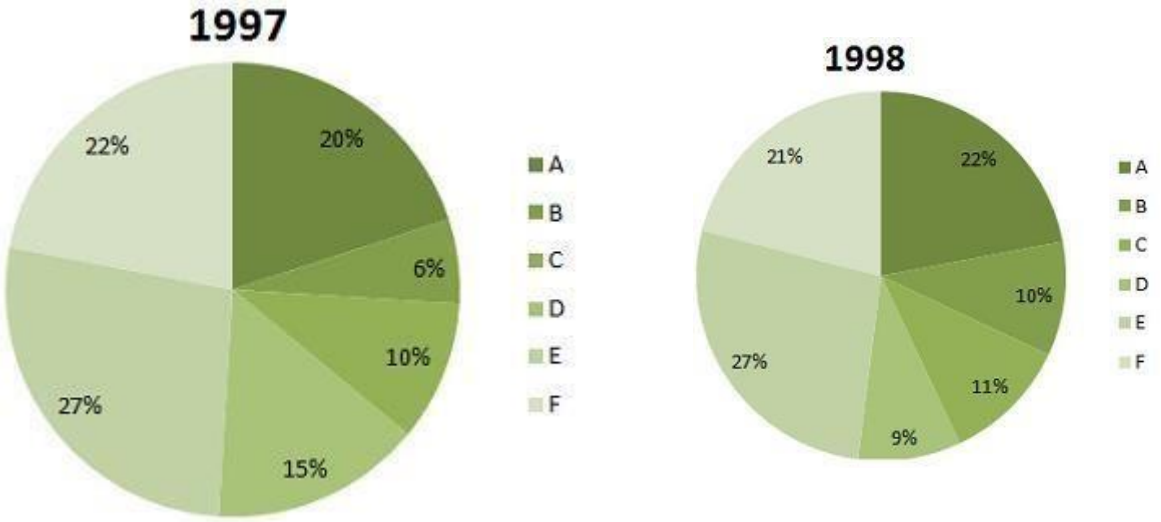

**Study the Pie-Chart and answer the following question**

**a) If there were 5,000 D type employees in 1998, what would have been its approximatepercentage in the company?**

A 8

B 12

C 14

D 10

Ans: D

4.

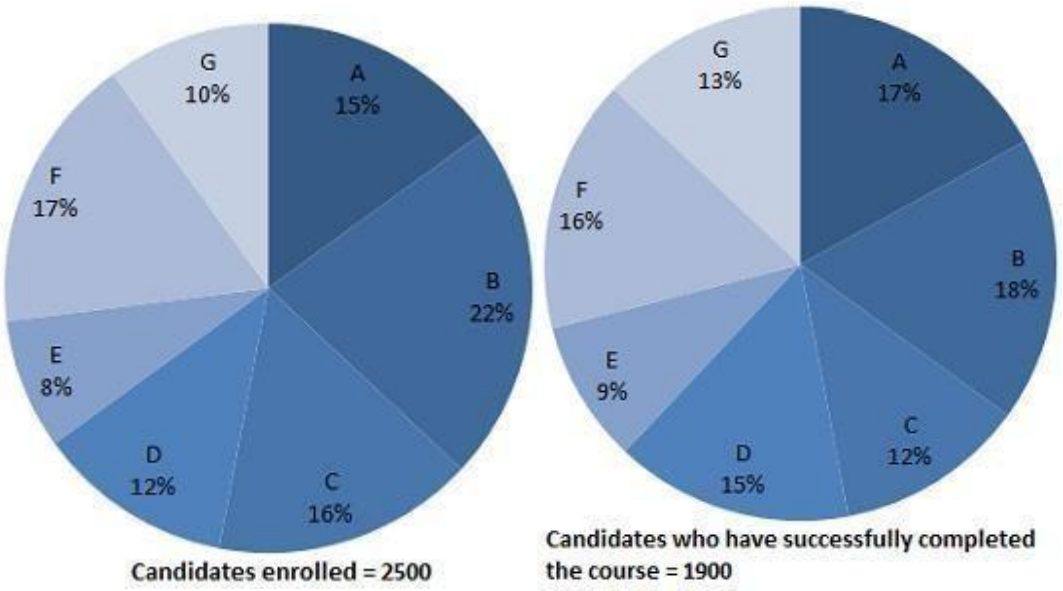


a)Which institute has the highest percentage of students successful to enrolled?

A D

B E

C A

D B

Ans: A

**5.**

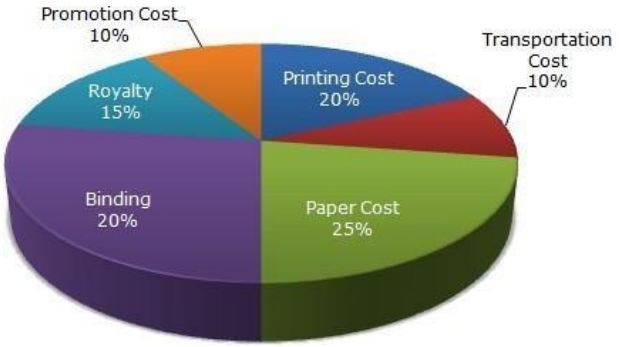

**The following pie-chart shows the percentage distribution of the expenditure incurred in publishing a book. Study the pie-chart and the answer the questions based on it.**

**a)If for a certain quantity of books, the publisher has to pay Rs. 30,600 as printing cost,then what will be amount of royalty to be paid for these books?**

A Rs. 19,450
B Rs. 21,200
C Rs. 22,950
D Rs. 26,150
Ans: C

**6.CUP : LIP :: BIRD : ?**
A. GRASS
B. FOREST
C. BEAK
D. BUSH
Answer: C. BEAK. You drink out of a cup with your lips. Similarly, birds bite grass with their beaks.

**7. Paw : Cat :: Hoof : ?**
A. Lamb
B. Horse
C. Elephant
D. Tiger
Answer: B. Horse. Cat's feet are called paws and horse's are called hoofs.

**8. Statements: In a one-day cricket match, the total runs made by a team were 200. Out of these 160runs were made by spinners.**
Conclusions:
80% of the team consists of spinners.
The opening batsmen were spinners.

A. Only conclusion I follows

B. Only conclusion II follows

C. Either I or II follows

D. Neither I nor II follows

E. Both I and II follow

Ans: Option D

**9. Yard is to inch as quart is to**
A gallon
B ounce
C milk
D liquid
Ans: B

**10 Careful is to cautious as boastful is to**
A arrogant
B humble
C joyful
D suspicious
Ans: A

**11. In a certain code language 'RISE' is written as '8419', and 'MEAL' is written as '5927'. Howis 'RAIL written in that code ?**

A 8429
B 8124
C 8247
D 8412
E 2948
Ans: C

**12.**

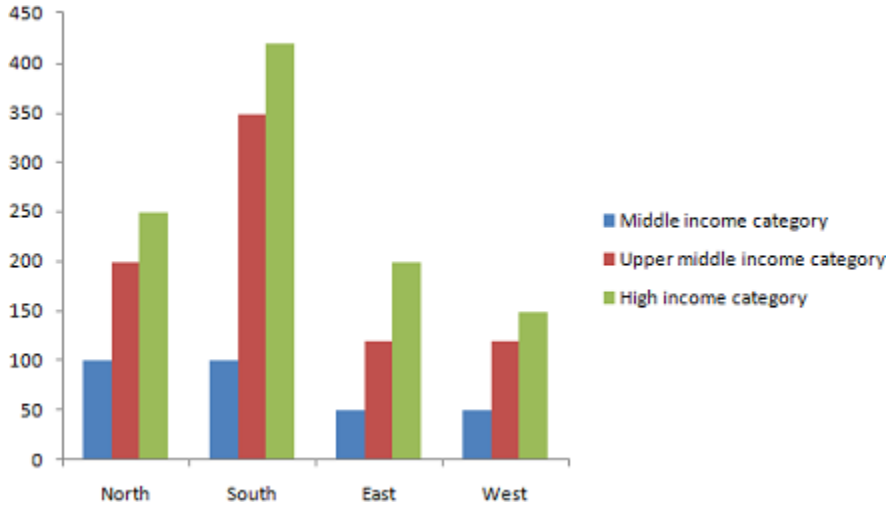

**Study the bar chart and data here and answer the following _**

| | Number of households in 1987-88 (in thousands) | Average household income in 1987-88 | Growth in average household income(1994-95 over 1987-88) |
|---|---|---|---|
| Middle income | 40 | RS. 30,000 | 50% |
| Upper middle income | 10 | RS. 50,000 | 60% |
| High income | 5 | RS. 75,000 | 90% |

**a) Which region showed the highest growth in number of households in all the income categories forthe period?**

A. North
B. South
C. West
D. None of these
Ans: B
Explanation: It can be seen from the graph that the southern region showed the highest growth in number of household in all the income categories for the period.

**b) What was the total household income in northern region for upper-middle class?**

A. Rs. 50 lakh
B. Rs. 500 million
C. Rs. 300 million
D. Cannot be determined
Ans: D
Explanation: We only know the total number of households for all four regions combined. No where have they given the region-wise break-up of this value. In the light of this, the given question cannot be answered.

**13. Prakash walked 30 metres towards West, took a left turn and walked 20 metres. He again took a left tum and walked 30 metres. He then took a right turn and stopped. Towards which direction was he facingwhen he stopped ?**

A South
B North
C East
D West

Ans: A

## SECTION 4 – 15 MARKS

## Digital Skills

**1. Which device is required for the Internet connection?**

A Joystick

B Modem

C CD Drive

D NIC Card

Ans: B

**2. Which of the following is a part of the Central Processing Unit?**

A Printer

B Key board

C Mouse

D Arithmetic & Logic unit

Ans: D

**3. Physical structure of computer is called_____.**

A Software

B Hardware

C Human ware

D All of these

Ans:B

**4. What is the most common tool used to restrict access to a computer system?**

A User logins

B Passwords

C Computer keys

D Access-control software

Ans: B

**5. The common name for the crime of stealing passwords is:**

A Jacking

B Identity theft

C Spoofing

D Hacking

Ans: C

## SECTION 5 – 10 MARKS

## Values and Ethics

**1 Ethical skills are:**

A Care of possession, posture, self-reliance

B Good behaviour, manners, good relationship and good environment

C Attention, calmness, concentration, self esteem

C Code of conduct, responsibility, efficiency, perseverance, punctuality

Ans: D

**2 What does perseverance mean?**

A Having or showing intelligence especially of higher value

B Doing something despite difficulty or delay in achieving success

C The state of showing no real interest

D Not supporting any of the sides involved in argument

Ans: B

**3. How does the individual come to be able to make moral decisions?**

1) By understanding his motives

2) By understanding the consequences of his actions

3) By being deterred and frightened of the penalties incurred on him for his action

4) By understanding the means adopted to execute action

A 1,2 and 3

B 1,3 and 4

C 1,2,3 and 4

D 1, 2 and 4

Ans: D

**4. Which of the following statements are true about 'Morale'**

1) It is a form of 'attitude'
2) It is reflected in positive feelings about the work group
3) It instills confidence that difficult goals can be achieved easily
4) It is the knowledge of the distinction between right and wrong action

A 1,2 and 3

B 1,2,3 and 4

C 2 and 3

D 2, 3 and 4

Ans: A

**5. The moral principles, standards of behaviour, or set of values that guide a person's actions inthe workplace is called-**

A Office place ethics
B factory place ethics
C behavioural ethics
D work place ethics
Ans: D

**********